Wednesday 6th January 2021

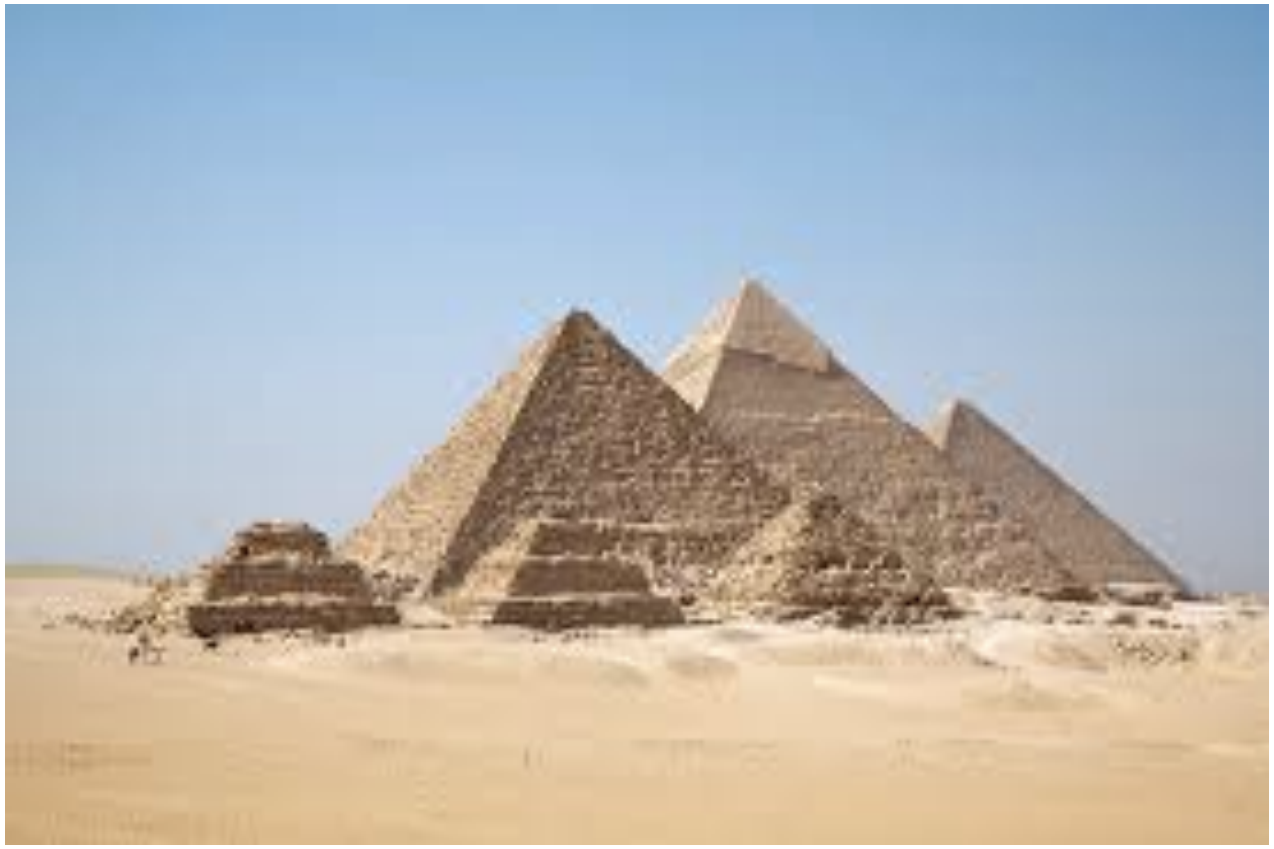

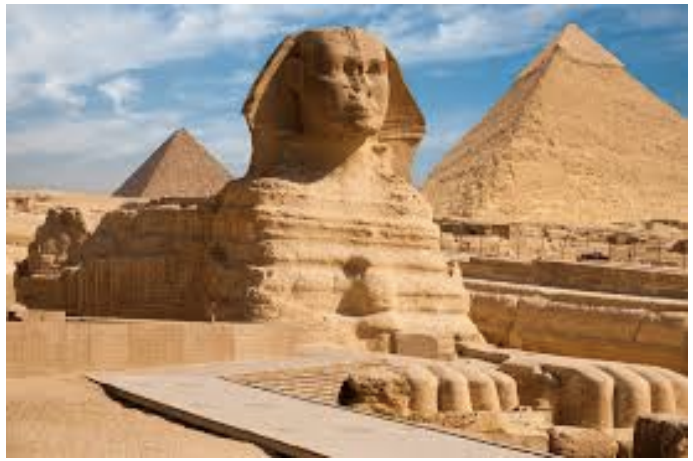

T: Can I create a timeline?

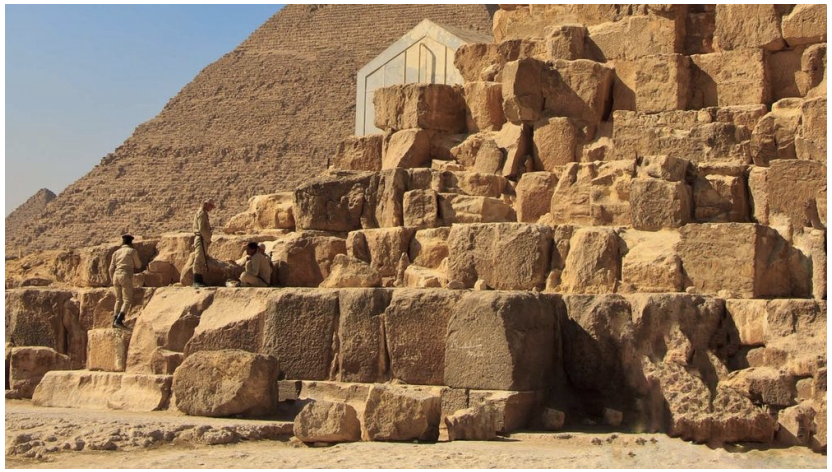

Tell someone in your household, two important facts you have learned today about the Egyptian pyramids.

Today's task:

Create a timeline to show when the different pyramids were built. Have a go at researching the dates. The answers are on the next slide.

From Mastaba to Pyramid

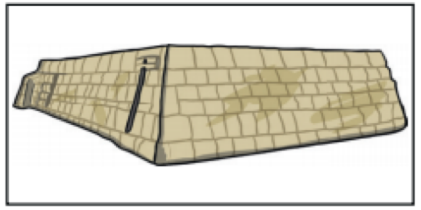

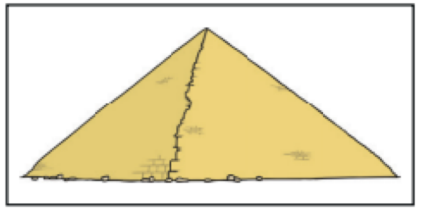

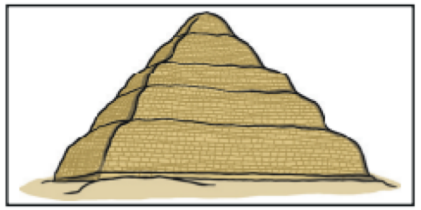

Read the description of types of pyramid. Match each description with the drawing.

True Pyramid
The tomb was built on a square base. The steps were filled and faced with limestone, giving it a smooth surface.

Built _____

Step Pyramid
Layers were added to the mastaba, giving it the appearance of a four-sided staircase.

Built _____

Mastaba

A flat-topped, rectangular building was erected over a burial chamber.

Built _____

Find out when these were built. Cut them out and put them on a timeline.

From Mastaba to Pyramid

Read the description of types of pyramid. Match each description with the drawing.

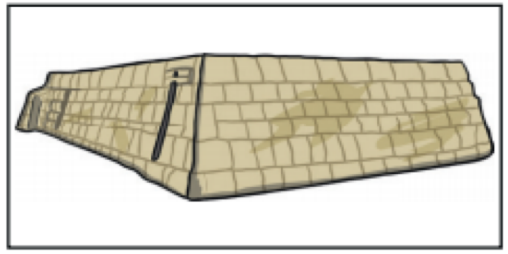

True Pyramid

The tomb was built on a square base. The steps were filled and faced with limestone, giving it a smooth surface.

Built 2575BC

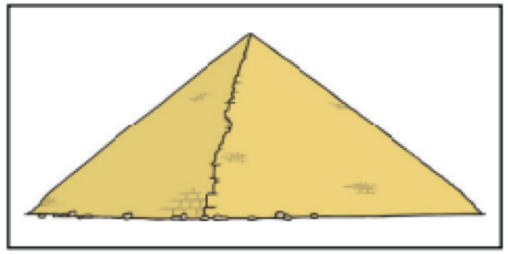

Step Pyramid

Layers were added to the mastaba, giving it the appearance of a four-sided staircase.

Built 2670BC

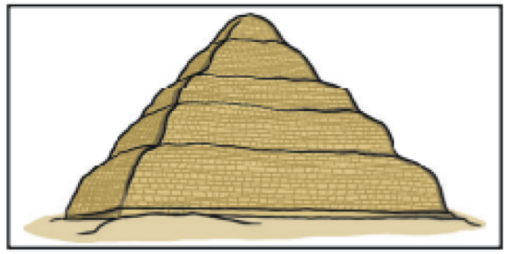

Mastaba

A flat-topped, rectangular building was erected over a burial chamber.

Built 2780BC

Find out when these were built. Cut them out and put them on a timeline.

Here is what your timeline should look like. Once you have drawn a picture of each pyramid, write a short description next to it.

From Mastaba to Pyramid

Timeline

Step pyramid

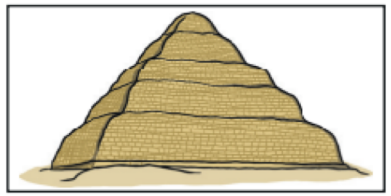

2670BC

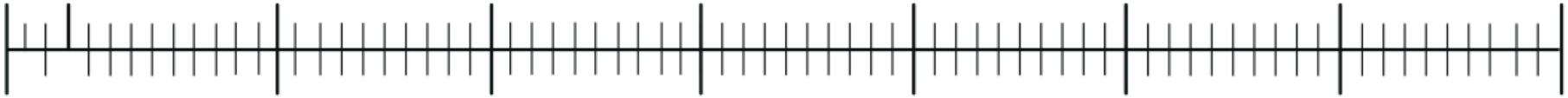

Mastaba

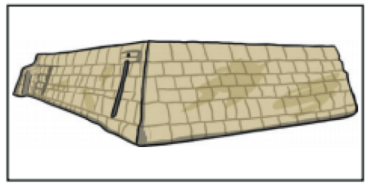

2780BC

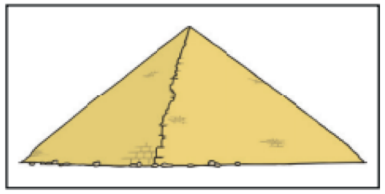

True pyramid

2575BC